Calculate the circumference and area of each circle.

1. 3 cm

2. 1 cm

3. 9 cm

4. 16 cm

5. 4 cm

6. 5 cm

7. 12 cm

8. 17 cm

9. 15 cm

10. 10 cm

11. 2 cm

12. 14 cm

13. 7 cm

14. 20 cm

15. 19 cm

16. 11 cm