Calculate the circumference and area of each circle.

1. 11 cm

2. 1 cm

3. 6 cm

4. 16 cm

5. 7 cm

6. 19 cm

7. 9 cm

8. 8 cm

9. 14 cm

10. 12 cm

11. 13 cm

12. 15 cm

13. 2 cm

14. 17 cm

15. 4 cm

16. 10 cm