Calculate the circumference and area of each circle.

1. 11 cm

2. 1 cm

3. 13 cm

4. 8 cm

5. 3 cm

6. 12 cm

7. 15 cm

8. 7 cm

9. 19 cm

10. 6 cm

11. 4 cm

12. 18 cm

13. 9 cm

14. 16 cm

15. 5 cm

16. 2 cm