Draw the clock hands to show the passage of time.

1.

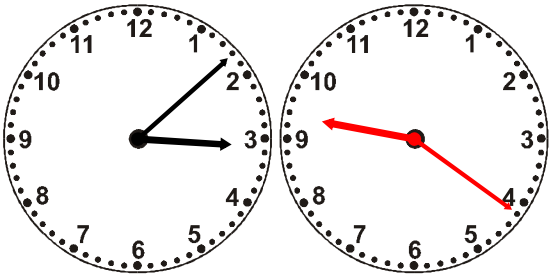

What time was it 5 hours 47 minutes ago?

2.

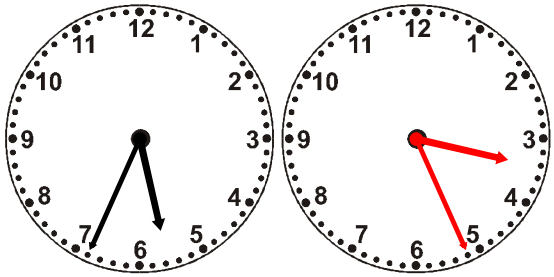

What time was it 2 hours 8 minutes ago?

3.

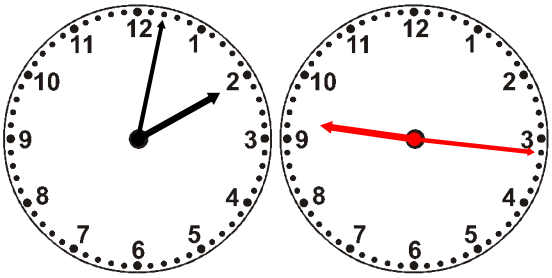

What time was it 4 hours 46 minutes ago?

4.

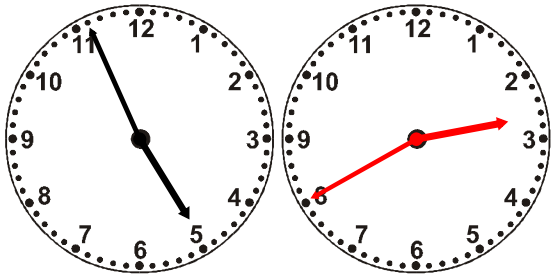

What time was it 2 hours 16 minutes ago?

5.

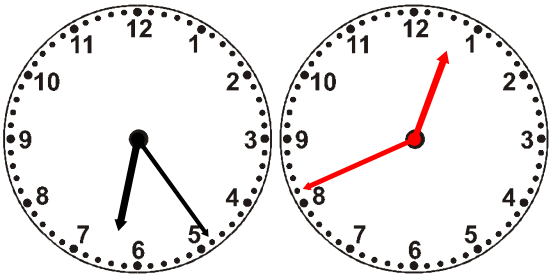

What time was it 5 hours 43 minutes ago?

6.

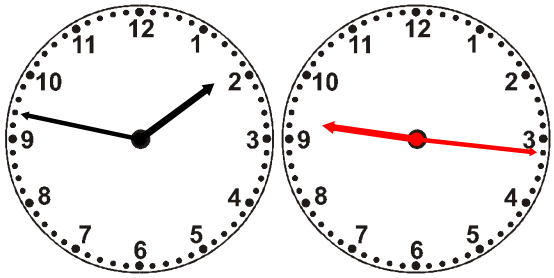

What time was it 4 hours 31 minutes ago?

7.

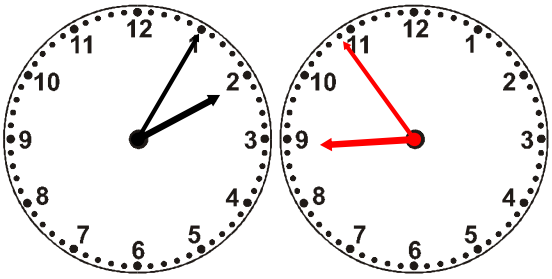

What time was it 5 hours 11 minutes ago?

8.

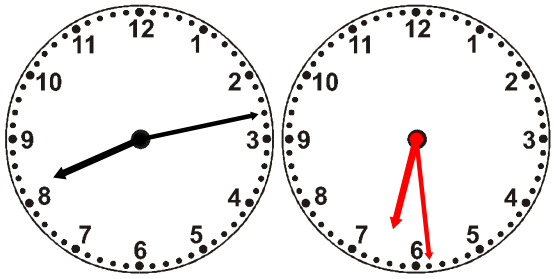

What time was it 1 hour 44 minutes ago?