Draw the clock hands to show the passage of time.

1.

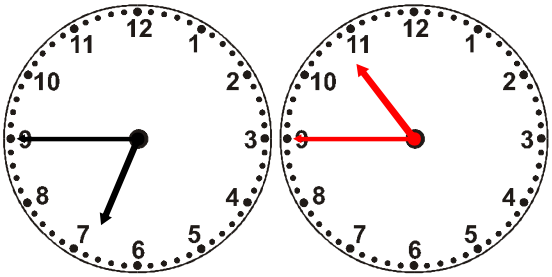

What time will it be in 4 hours 0 minutes?

2.

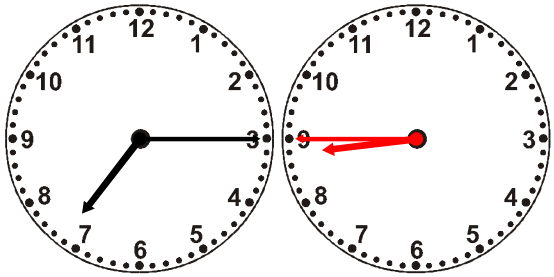

What time will it be in 1 hour 30 minutes?

3.

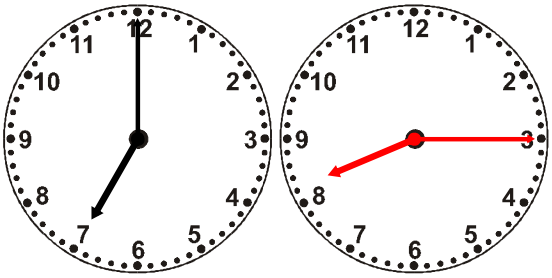

What time will it be in 1 hour 15 minutes?

4.

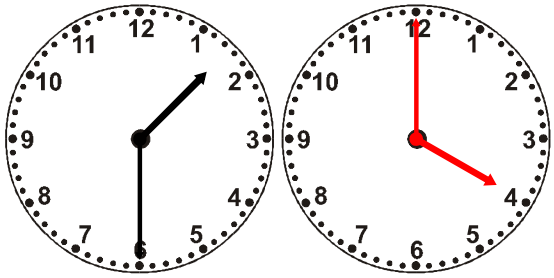

What time will it be in 2 hours 30 minutes?

5.

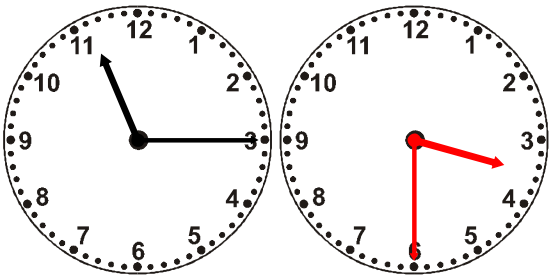

What time will it be in 4 hours 15 minutes?

6.

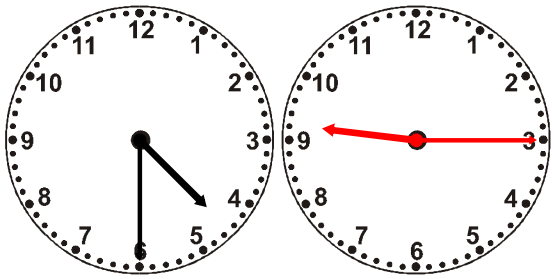

What time will it be in 4 hours 45 minutes?

7.

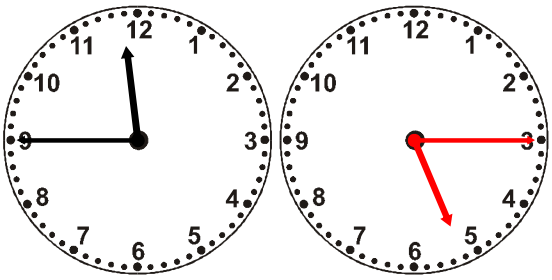

What time will it be in 5 hours 30 minutes?

8.

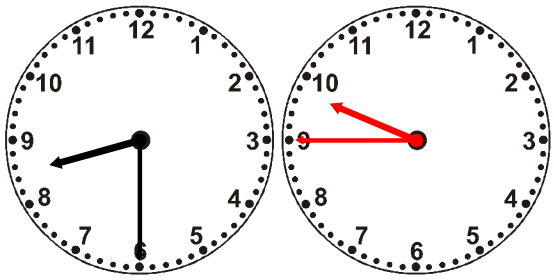

What time will it be in 1 hour 15 minutes?