Shade the grid according to the stated fraction.

1. 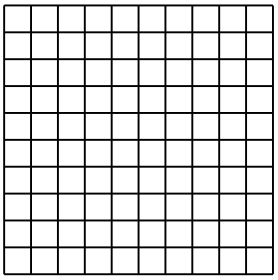 = $\frac{77}{100}$

2. 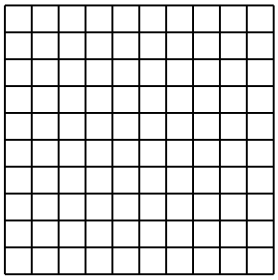 = $\frac{73}{100}$

3. 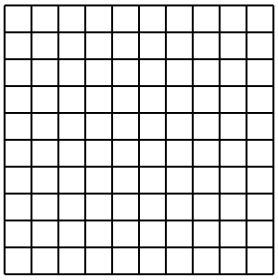 = $\frac{13}{50}$

4. 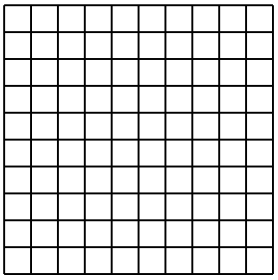 = $\frac{33}{50}$

5. 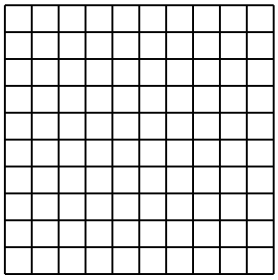 = $\frac{19}{100}$

6. 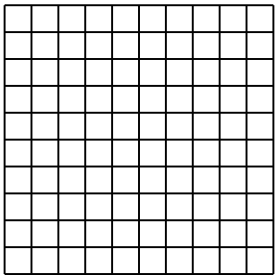 = $\frac{17}{25}$

7. 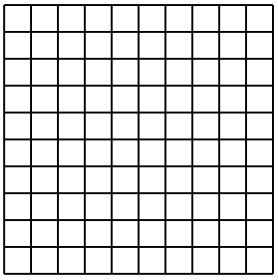 = $\frac{31}{100}$

8. 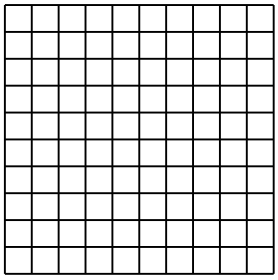 = $\frac{19}{50}$

9. 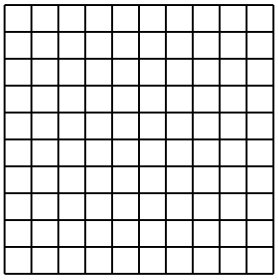 = $\frac{1}{25}$

10. 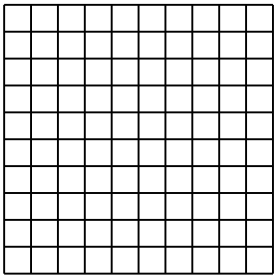 = $\frac{8}{25}$

11. 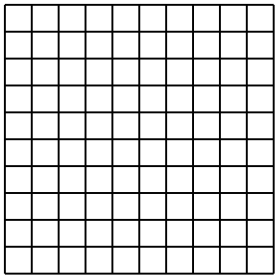 = $\frac{19}{25}$

12. 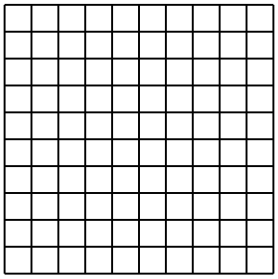 = $\frac{63}{100}$

13. 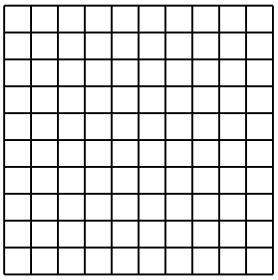 = $\frac{1}{10}$

14. 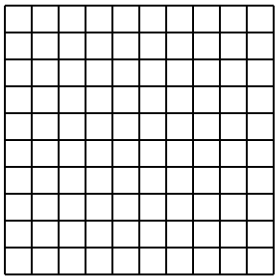 = $\frac{57}{100}$

15. 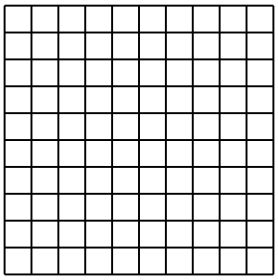 = $\frac{29}{50}$