Shade the grid according to the stated fraction.

1. 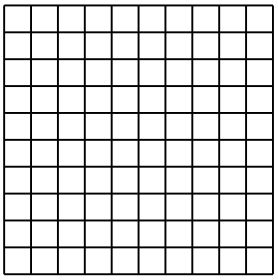 = $\frac{11}{50}$

2. 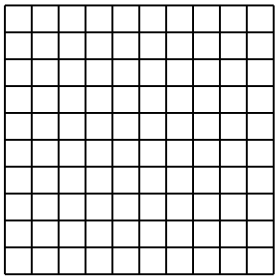 = $\frac{7}{50}$

3. 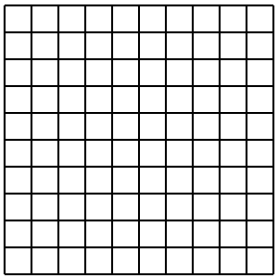 = $\frac{17}{25}$

4. 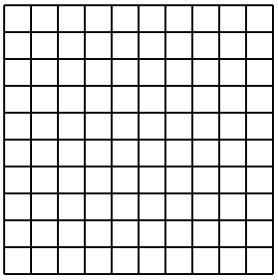 = $\frac{7}{10}$

5. 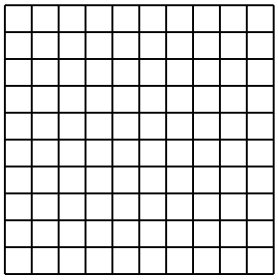 = $\frac{13}{20}$

6. 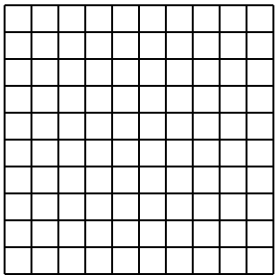 = $\frac{79}{100}$

7. 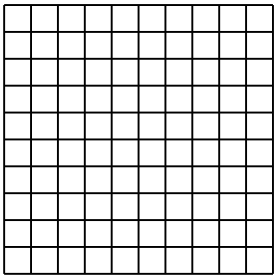 = $\frac{63}{100}$

8. 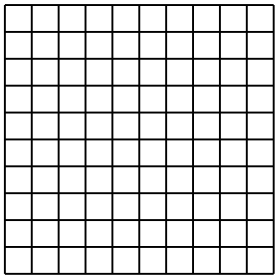 = $\frac{17}{100}$

9. 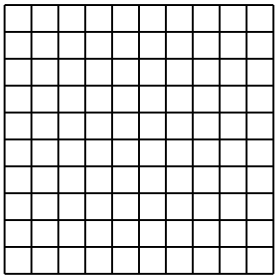 = $\frac{11}{25}$

10. 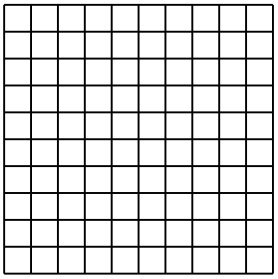 = $\frac{1}{50}$

11. 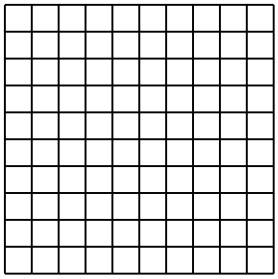 = $\frac{53}{100}$

12. 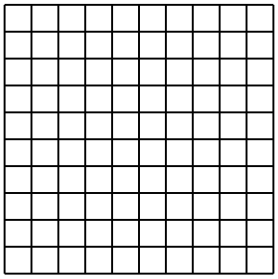 = $\frac{9}{100}$

13. 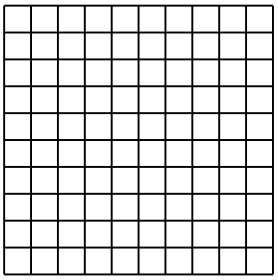 = $\frac{91}{100}$

14. 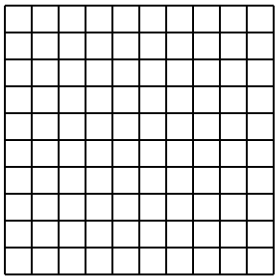 = $\frac{37}{100}$

15. 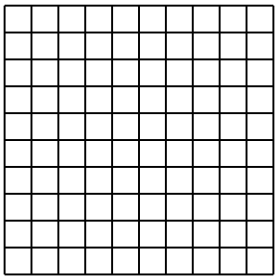 = $\frac{31}{50}$