Shade the grid according to the stated fraction.

1. 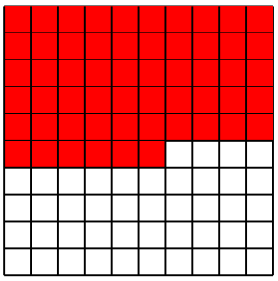 = $\frac{14}{25}$

2. 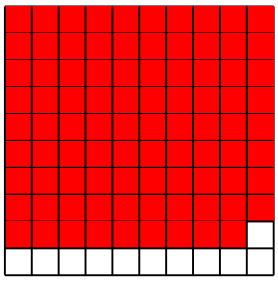 = $\frac{89}{100}$

3. 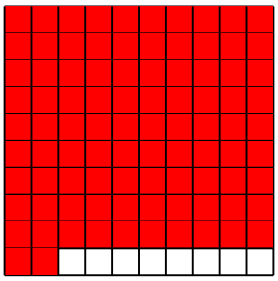 = $\frac{23}{25}$

4. 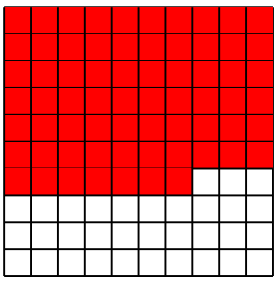 = $\frac{67}{100}$

5. 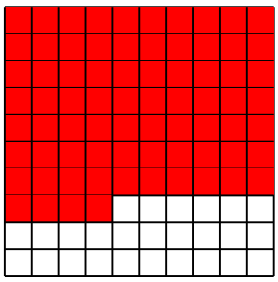 = $\frac{37}{50}$

6. 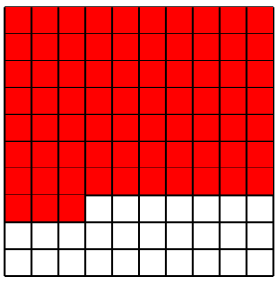 = $\frac{73}{100}$

7. 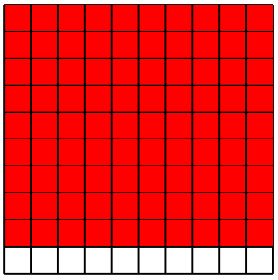 = $\frac{9}{10}$

8. 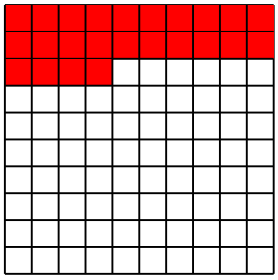 = $\frac{6}{25}$

9. 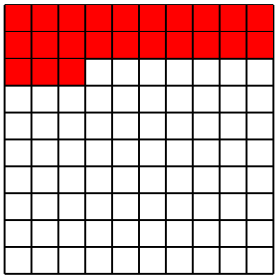 = $\frac{23}{100}$

10. 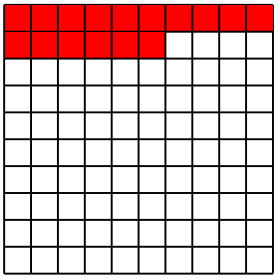 = $\frac{4}{25}$

11. 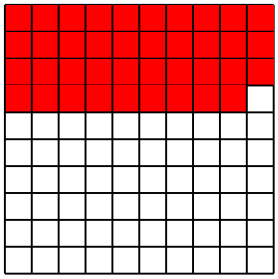 = $\frac{39}{100}$

12. 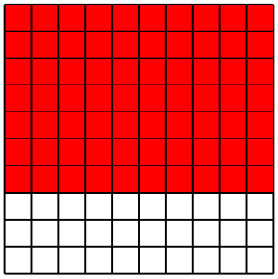 = $\frac{7}{10}$

13. 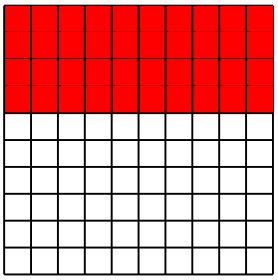 = $\frac{2}{5}$

14. 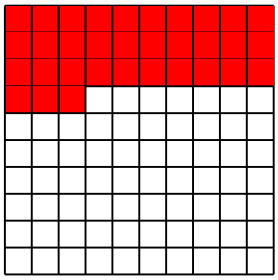 = $\frac{33}{100}$

15. 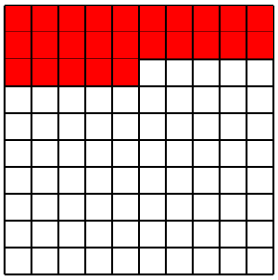 = $\frac{1}{4}$