Shade the grid according to the stated fraction.

1. 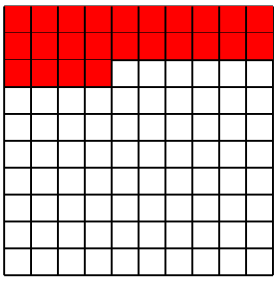 = $\frac{6}{25}$

2. 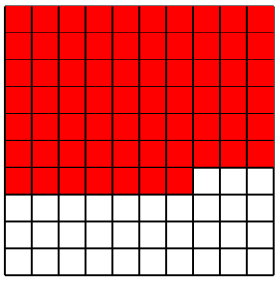 = $\frac{67}{100}$

3. 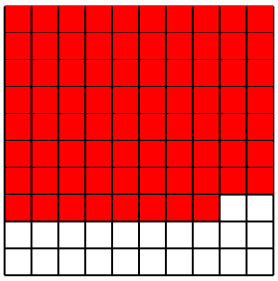 = $\frac{39}{50}$

4. 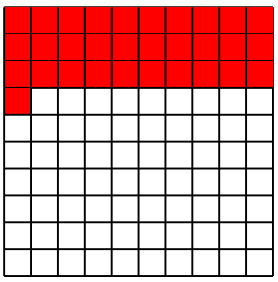 = $\frac{31}{100}$

5. 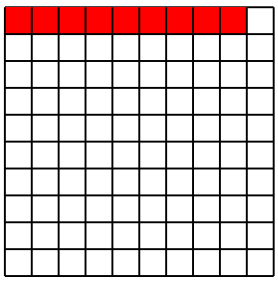 = $\frac{9}{100}$

6. 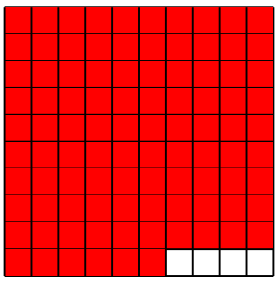 = $\frac{24}{25}$

7. 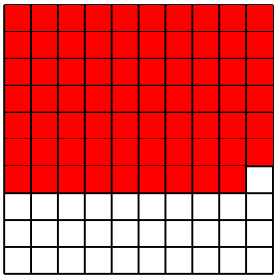 = $\frac{69}{100}$

8. 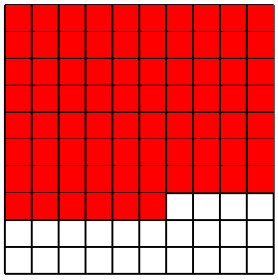 = $\frac{19}{25}$

9. 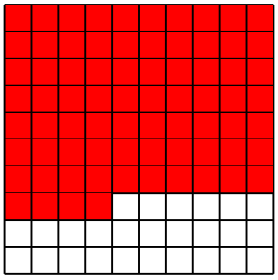 = $\frac{37}{50}$

10. 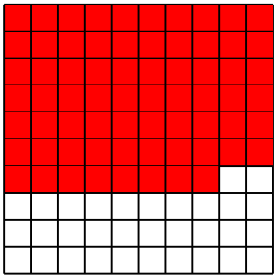 = $\frac{17}{25}$

11. 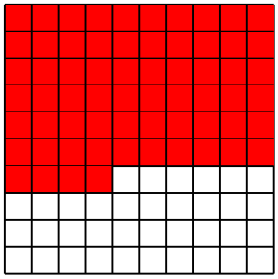 = $\frac{16}{25}$

12. 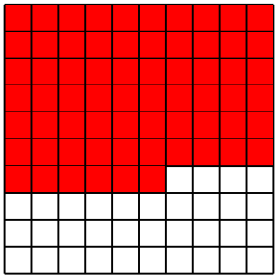 = $\frac{33}{50}$

13. 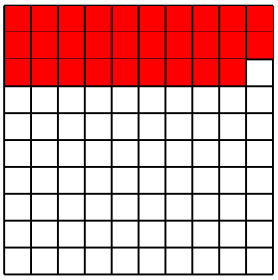 = $\frac{29}{100}$

14. 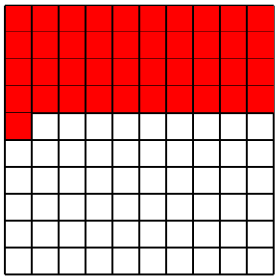 = $\frac{41}{100}$

15. 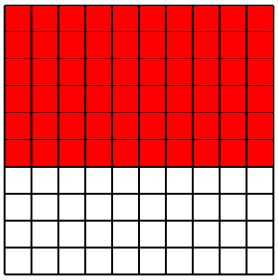 = $\frac{3}{5}$