Shade the grid according to the stated fraction.

1. 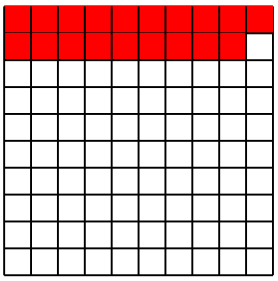 = $\frac{19}{100}$

2. 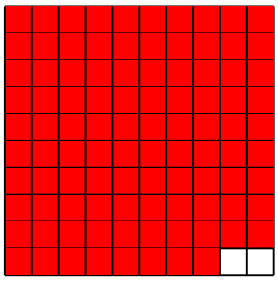 = $\frac{49}{50}$

3. 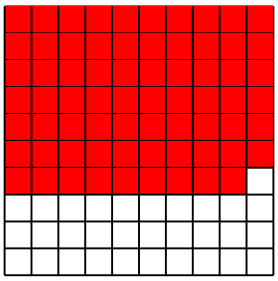 = $\frac{69}{100}$

4. 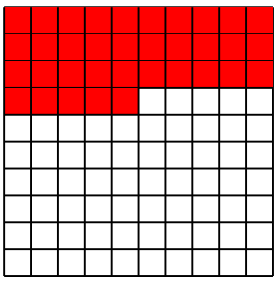 = $\frac{7}{20}$

5. 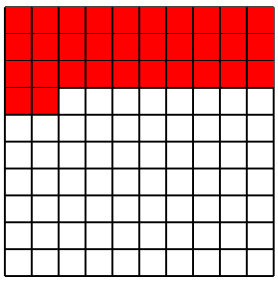 = $\frac{8}{25}$

6. 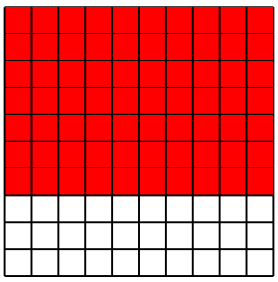 = $\frac{7}{10}$

7. 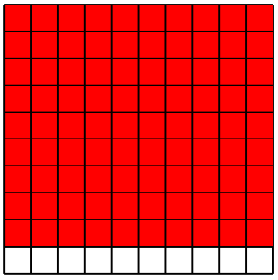 = $\frac{9}{10}$

8. 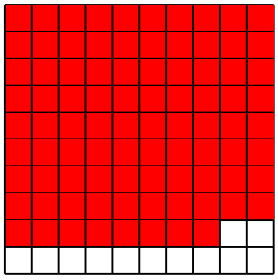 = $\frac{22}{25}$

9. 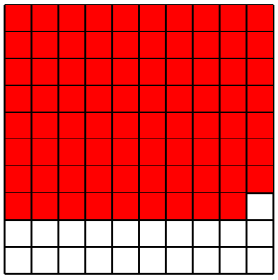 = $\frac{79}{100}$

10. 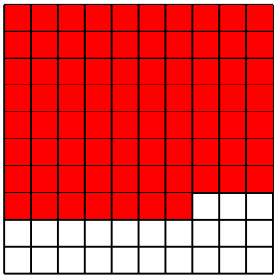 = $\frac{77}{100}$

11. 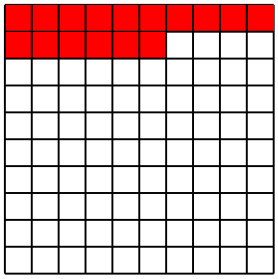 = $\frac{4}{25}$

12. 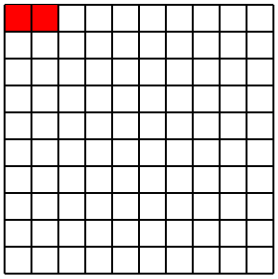 = $\frac{1}{50}$

13. 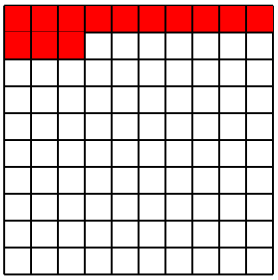 = $\frac{13}{100}$

14. 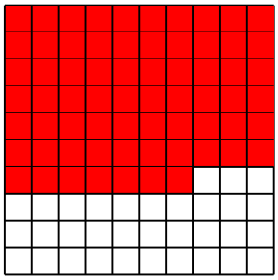 = $\frac{67}{100}$

15. 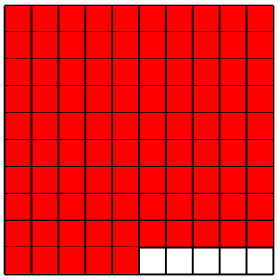 = $\frac{19}{20}$