Draw the clock hands to show the passage of time.

1.

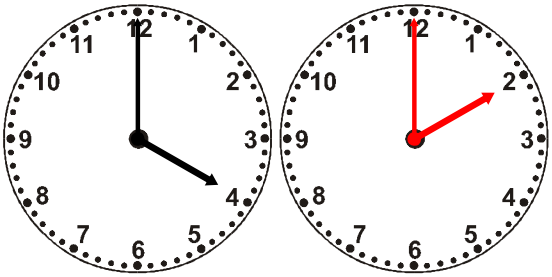

What time was it 2 hours 0 minutes ago?

2.

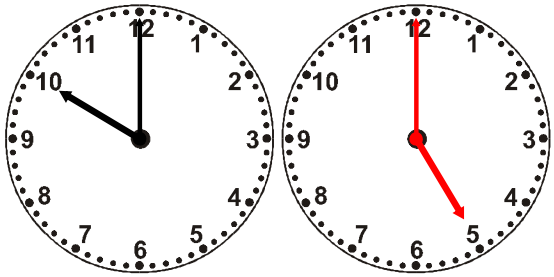

What time was it 5 hours 0 minutes ago?

3.

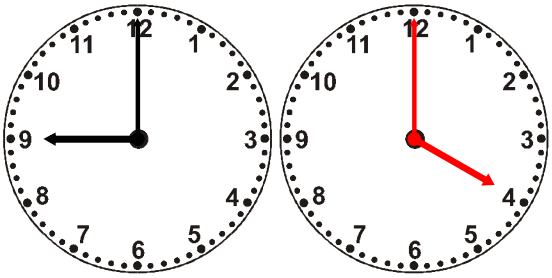

What time was it 5 hours 0 minutes ago?

4.

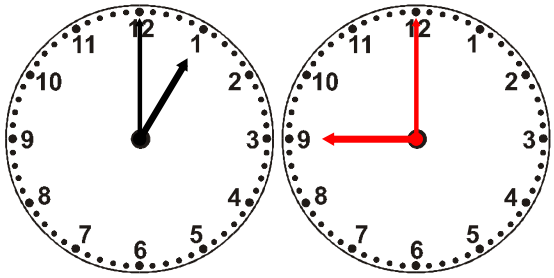

What time was it 4 hours 0 minutes ago?

5.

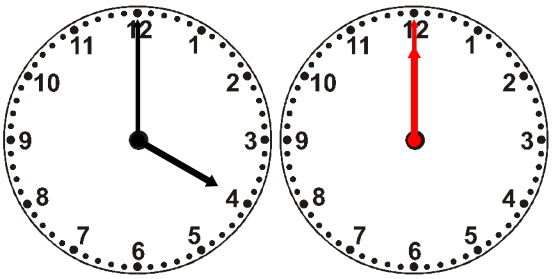

What time was it 4 hours 0 minutes ago?

6.

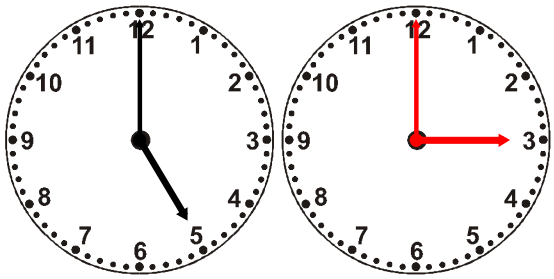

What time was it 2 hours 0 minutes ago?

7.

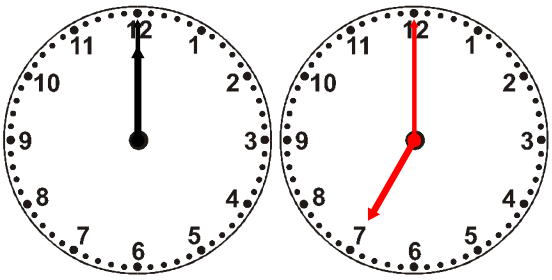

What time was it 5 hours 0 minutes ago?

8.

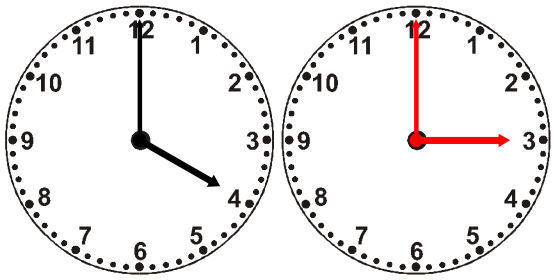

What time was it 1 hour 0 minutes ago?