Complete each family of facts.

1.

45
9 5

× =
× =
÷ =
÷ =

2.

48
8 6

× =
× =
÷ =
÷ =

3.

12
3 4

× =
× =
÷ =
÷ =

4.

70
10 7

× =
× =
÷ =
÷ =

5.

54
9 6

× =
× =
÷ =
÷ =

6.

27
9 3

× =
× =
÷ =
÷ =

7.

9
1 9

× =
× =
÷ =
÷ =

8.

2
2 1

× =
× =
÷ =
÷ =

9.

80
10 8

× =
× =
÷ =
÷ =