Shade the grid according to the stated fraction.

1. 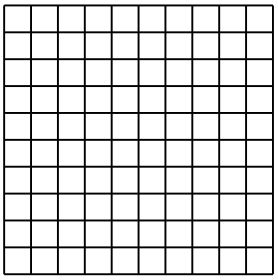 = $\frac{11}{25}$

2. 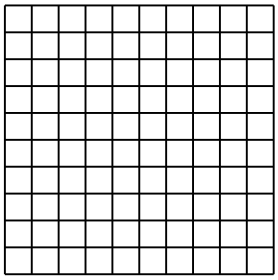 = $\frac{21}{25}$

3. 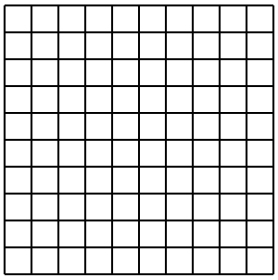 = $\frac{3}{4}$

4. 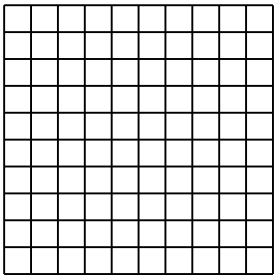 = $\frac{53}{100}$

5. 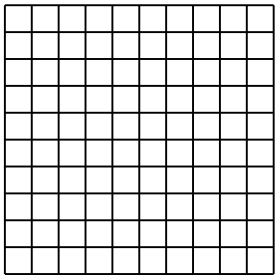 = $\frac{31}{50}$

6. 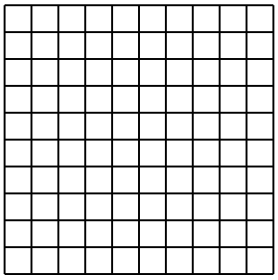 = $\frac{13}{20}$

7. 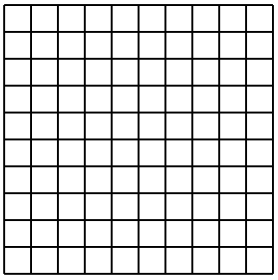 = $\frac{1}{20}$

8. 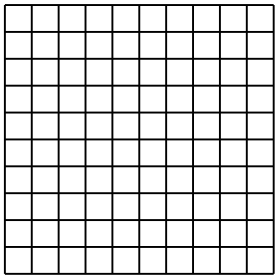 = $\frac{87}{100}$

9. 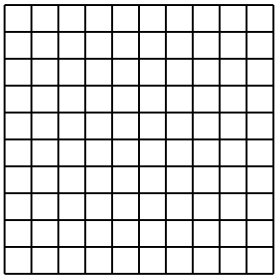 = $\frac{83}{100}$

10. 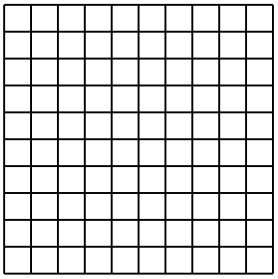 = $\frac{27}{100}$

11. 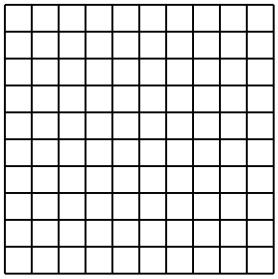 = $\frac{33}{50}$

12. 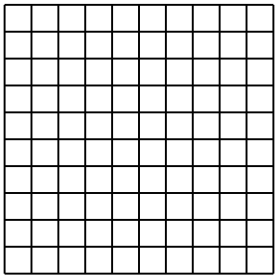 = $\frac{61}{100}$

13. 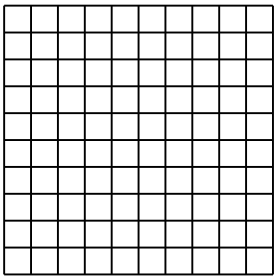 = $\frac{31}{100}$

14. 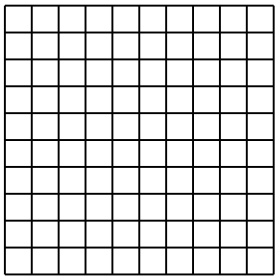 = $\frac{9}{10}$

15. 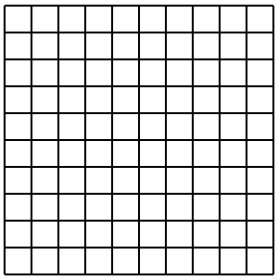 = $\frac{12}{25}$